Fractions

Name: _____

What fraction of the shape is shaded?

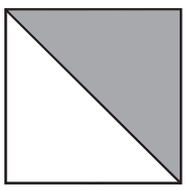

$\frac{1}{2}$

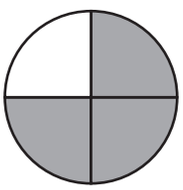

_____

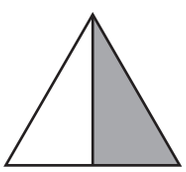

_____

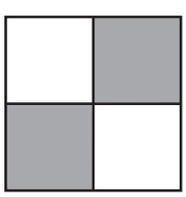

_____

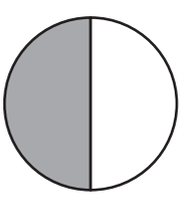

_____

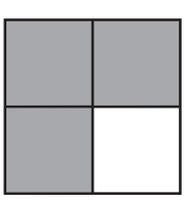

_____

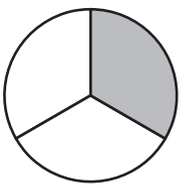

_____

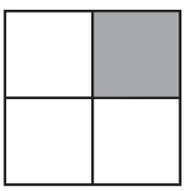

_____

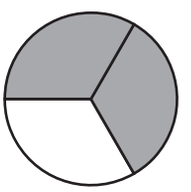

_____

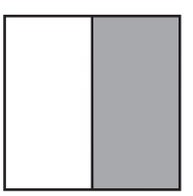

_____

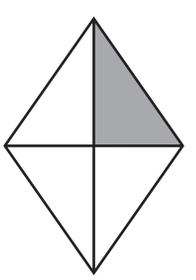

_____

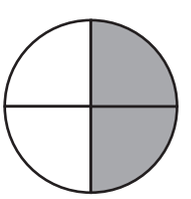

_____